Name: _____

Date: _____ Period: _____

Integer Worksheet

Adding and Subtracting:

Problem	Number Line	Integer Chips	Rule
1)			
2)			
3)			
4)			
5)			
6)			
7)			
8)			